1

Reading a MAP GRID

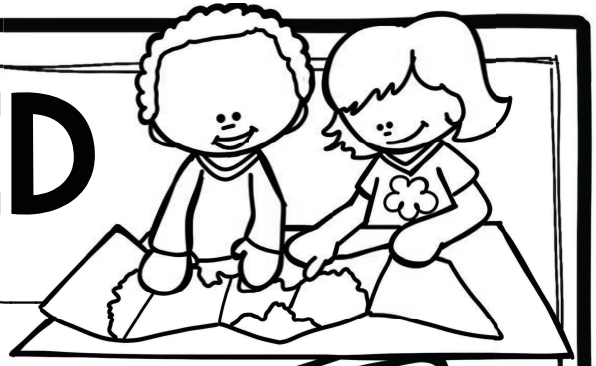

NAME: _____

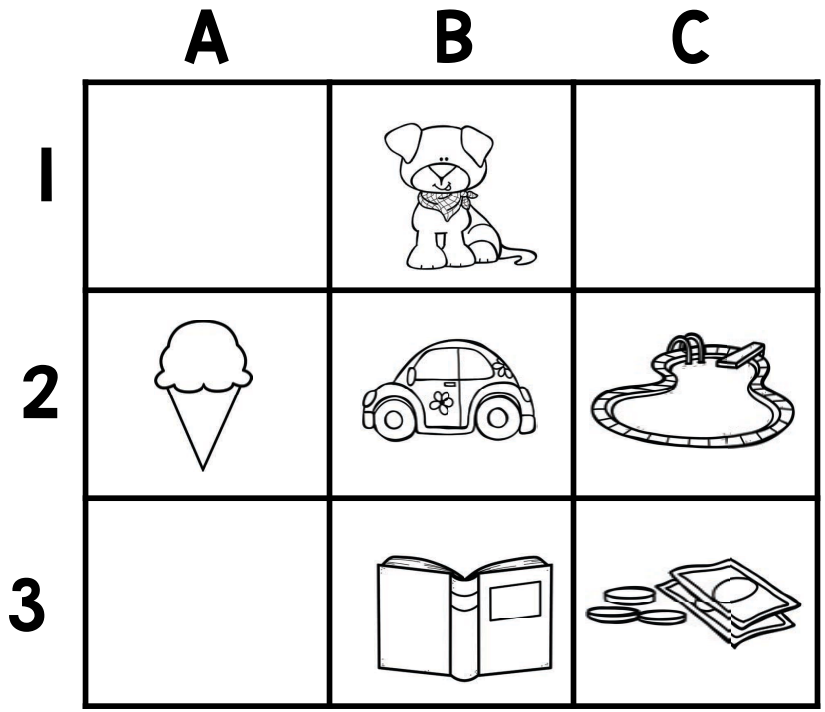

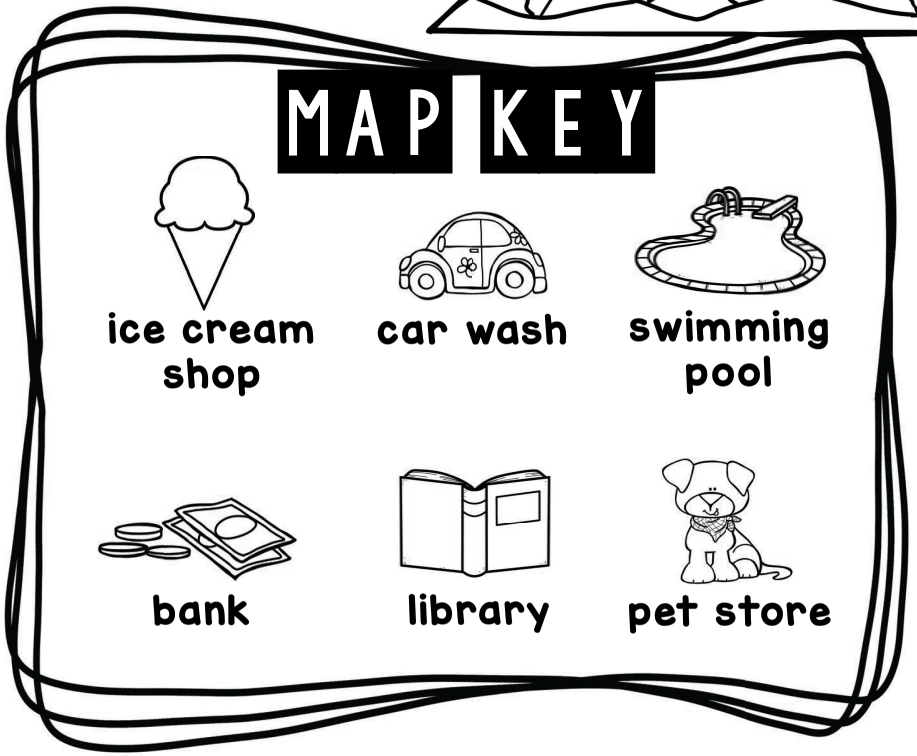

© Keeping My Kiddo Busy 2020 keepingmykiddobusy.com

1. What is located in square **C2**? _____

2. What is located in square **B1**? _____

3. Which ■ is the **library** in? ☐

3. Which ■ is the **bank** in? ☐

2

Let's Make a MAP GRID

© Keeping My Kiddo Busy 2020 keepingmykiddobusy.com

NAME: _____

The 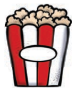 is located at **3C**.

The 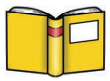 is located at **2A**.

The 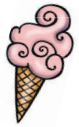 is located at **3B**.

The 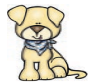 is located at **1B**.

The 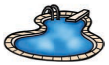 is located at **1A**.

The 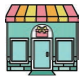 is located at **2C**.

MAP KEY

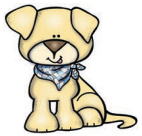
pet store

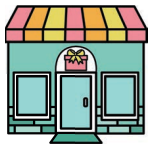
gift shop

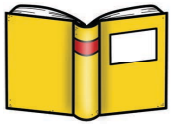
library

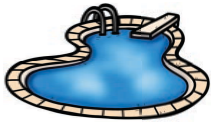
swimming pool

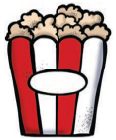
movie theater

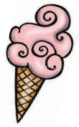
ice cream shop

	A	B	C
1			
2			
3			

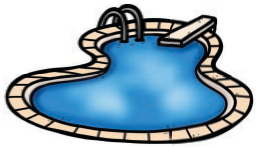

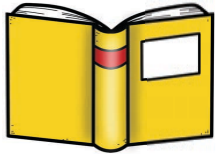

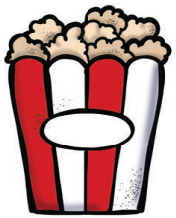

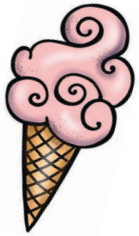

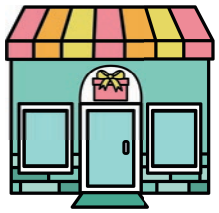

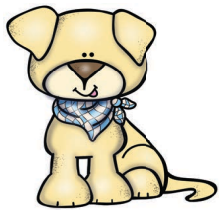

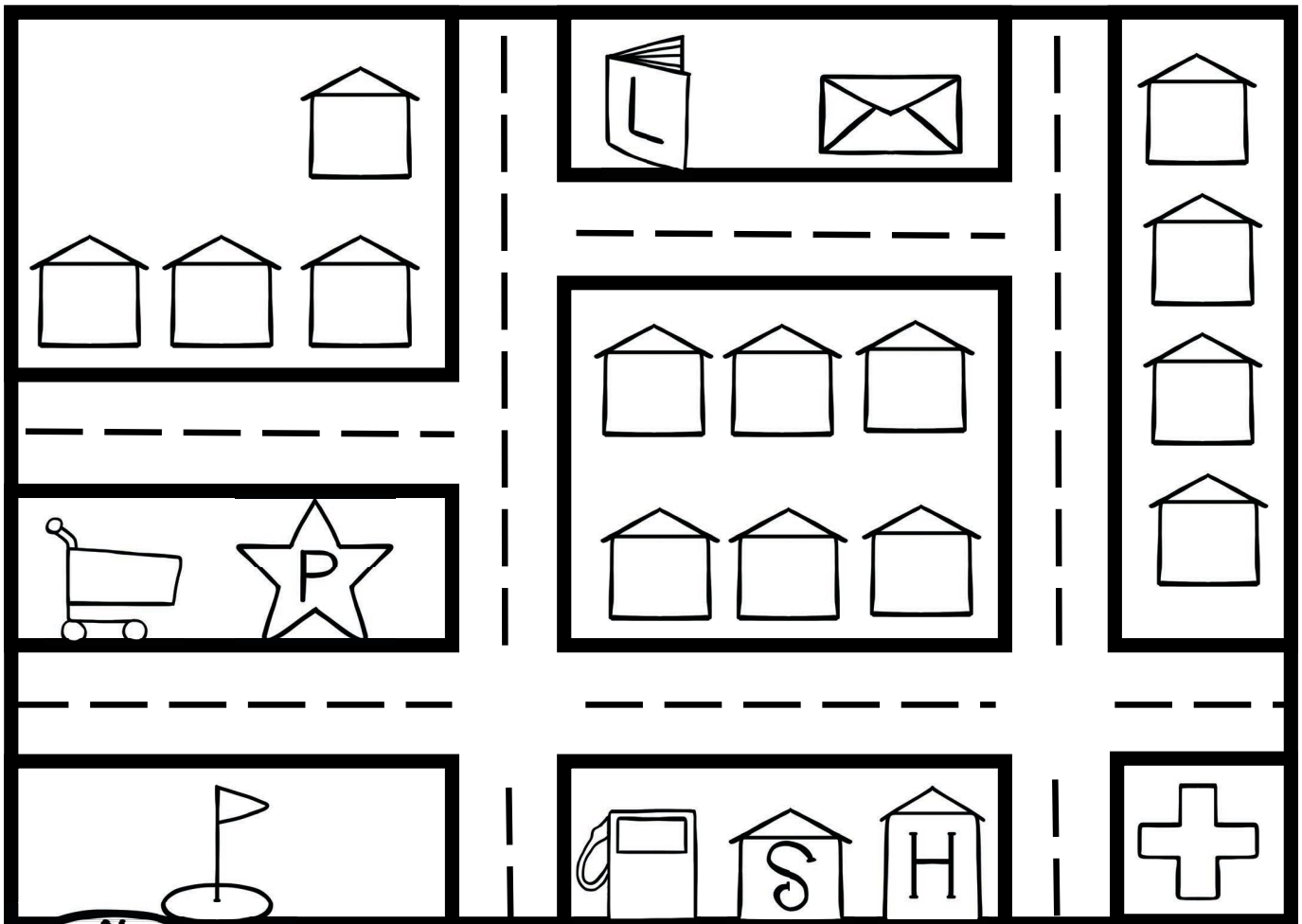

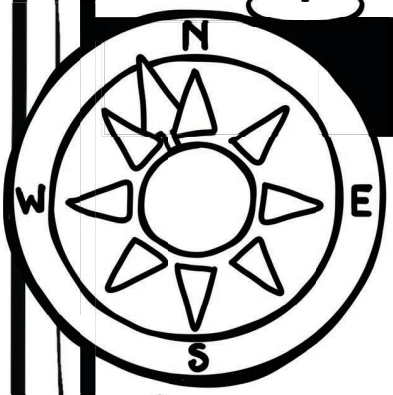

SMITHVILLE MAP KEY

- police station
- house
- library
- hospital
- golf course
- post office
- school
- hotel
- gas station
- grocery store

Name:

How many houses are in Smithville? _____

What is east of the school S ? _____

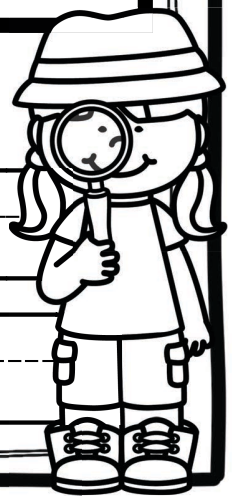

©Keeping My Kiddo Busy, LLC 2020 keepingmykiddobusy.com All Rights Reserved

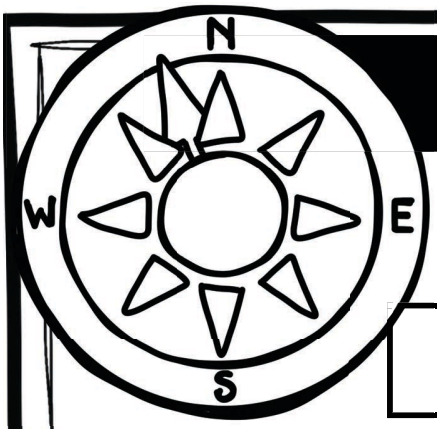

ALL ABOUT SMITHVILLE

Look at the map and answer the following questions.

north	south	east	west

If you're at the police station ☆, which direction do you need to travel to get to the golf course ⚐?

_____

_____

_____

If you're at the gas station ⛽, which direction do you need to travel to get to the hotel 🏨?

_____

_____

_____

If you're at the hotel 🏨 and you travel east, which building will you end up at?

_____

_____

_____

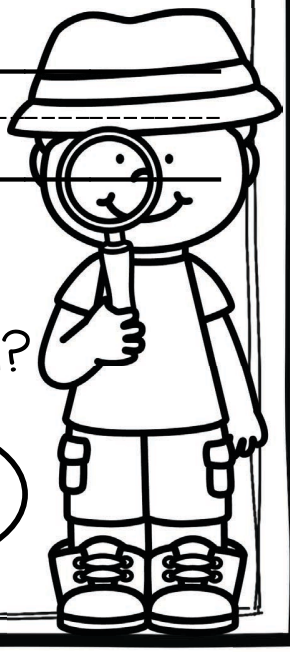

Which corner of the map is the hospital ✚ in?

northwest | southwest | southeast | northeast

©Keeping My Kiddo Busy, LLC 2020 keepingmykiddobusy.com All Rights Reserved